Fundamentals Review Diagnostic

Music Theory 2 Pre-Test

Intervals: Fill in note ABOVE given at indicated interval.

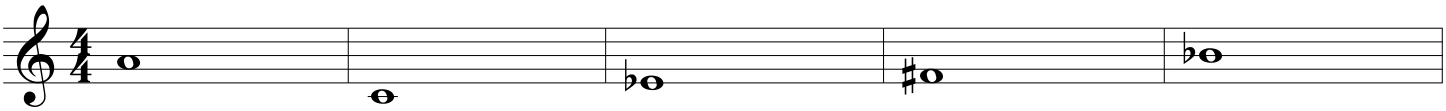

P4 m7 m3 M6 A4

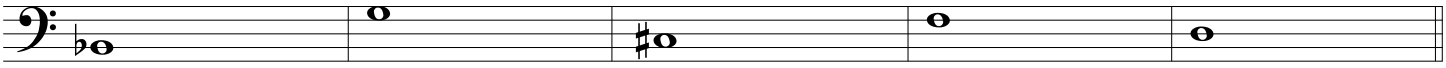

m2 m6 P5 M7 M3

Name the INVERSION of each interval:

1. m3 _____
2. P4 _____
3. M7 _____
4. m6 _____
5. M6 _____

Provide key signatures as indicated.

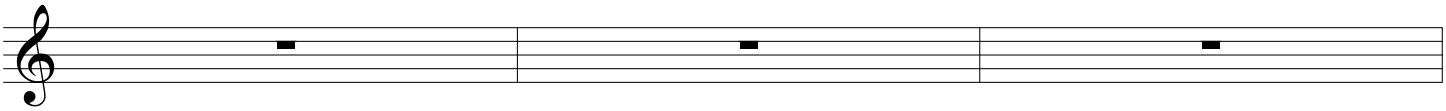

D Major Ab Major E Minor

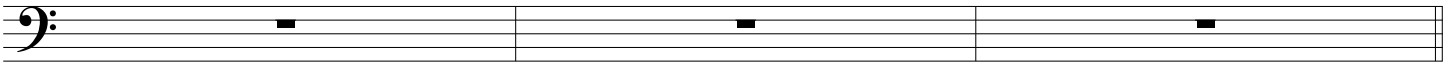

Bb Minor E Major G Minor

© 2015 Dr. Watson's Porche 911 Turbo Fund.
All rights reserved.

Write out the following scales using accidentals, NOT a key signature.

B Major

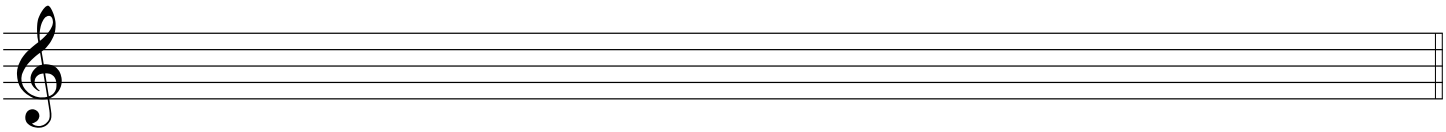

Eb Major

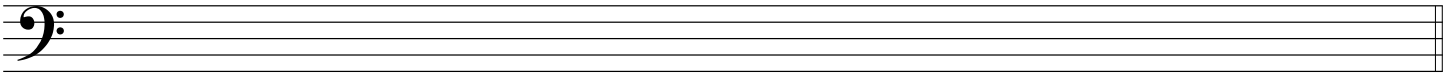

F# Minor

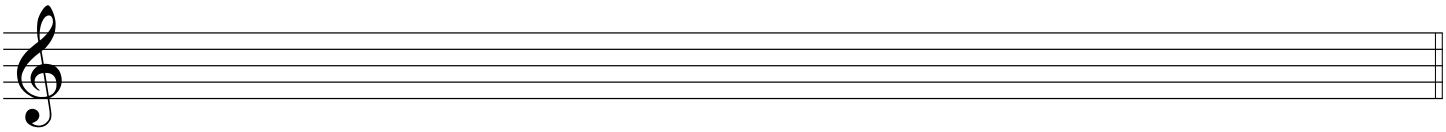

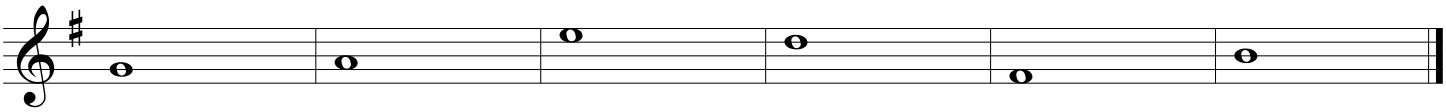

Place the correct ROMAN NUMERAL chord symbol in the blank below each triad/chord (in G Major).

_____ _____ _____ _____ _____ _____